Floor Pattern

The diagram shows a floor pattern.

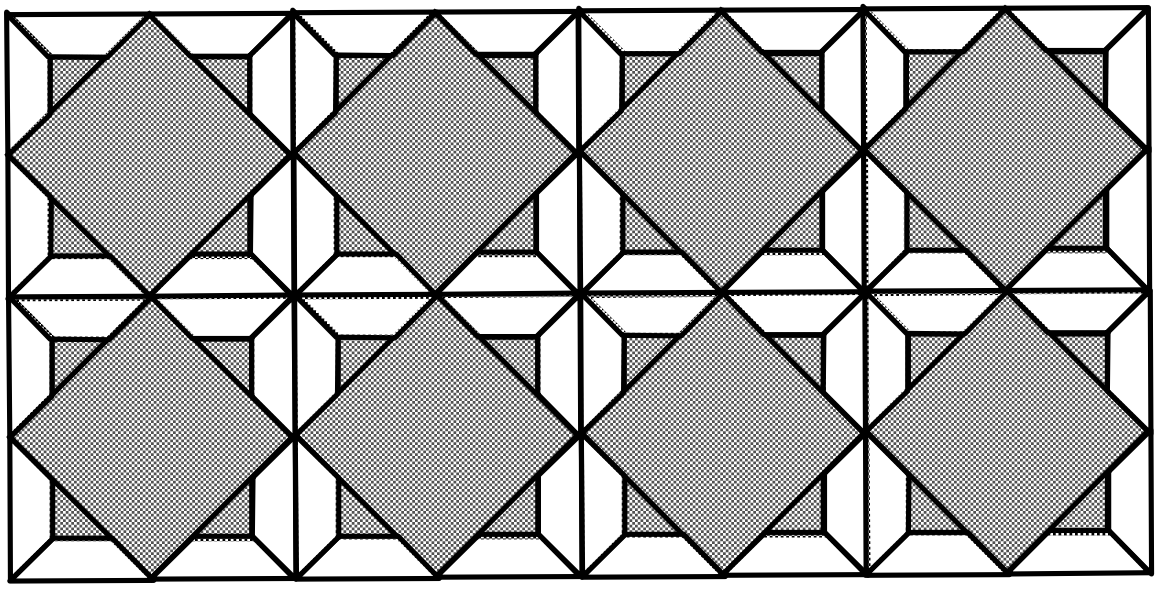

In the floor pattern, the shaded part is made by overlapping two equal squares.

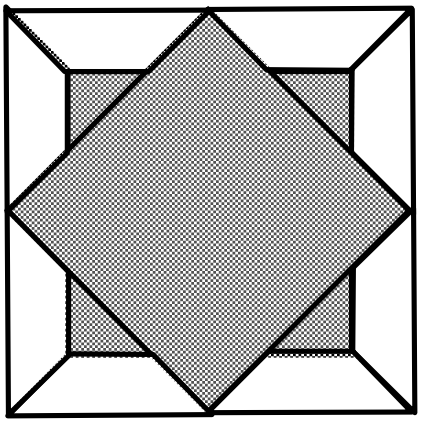

Copyright © 2011 by Mathematics Assessment Resource Service. All rights reserved.

The shaded shape can also be seen as a set of eight equal kites.

1.

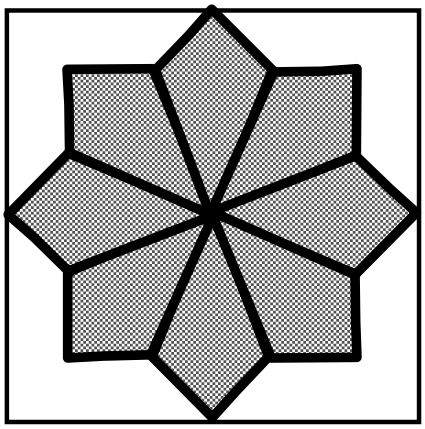

Find the measures of all four angles of the kites.

   Explain how you obtained your answers.

2.

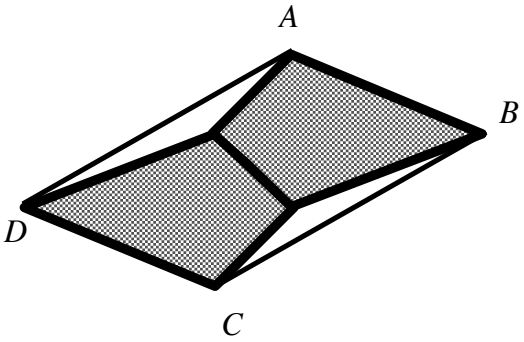

Two of the kites can fit together to make a hexagon.

   Prove that the quadrilateral ABCD is a parallelogram.

Copyright © 2011 by Mathematics Assessment Resource Service. All rights reserved.